Helsinki University of Technology, Laboratory for Theoretical Computer Science KH

# T-79.4301 Parallel and Distributed Systems

Examination, August 31, 2006

**Please note the following: To pass the course you need at least 50% of the home assignment points. Please contact the Lecturer after the exam if you've not completed the home assignments successfully.**

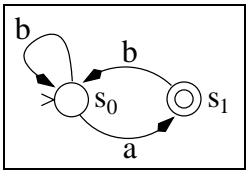

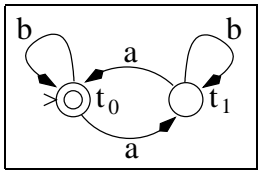

**Assignment 1** Consider the following finite state automata $A_1$ and $A_2$, where $\Sigma_1 = \Sigma_2 = \{a,b\}$.

$A_1$:

$A_2$:

(a) Construct the finite state automaton $A_a = A_1 \cap A_2$.

(b) Construct the finite state automaton $A_b$ that accepts the complement of the language accepted by the automaton $A_a$.

**Assignment 2** Consider the following three labelled transition systems (LTSs) $L_1$, $L_2$, and $L_3$:

$L_1: \quad \Sigma_1 = \{a,b,c,d\}$

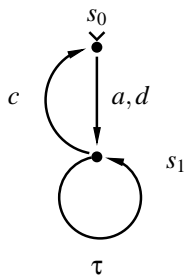


$L_2: \quad \Sigma_2 = \{a,b,c\}$

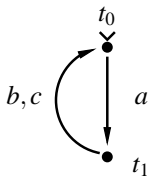


$L_3: \quad \Sigma_3 = \{b,c,d\}$

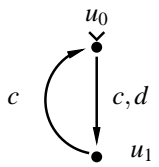


(a) Compute the parallel composition $L = L_1 || L_2 || L_3$.

(b) Does $L$ contain any conflicts? If it does, please give a list consisting of all the triples $(v,t,t')$, where: $v$ is a global state of $L$ where a conflict occurs and $t,t'$ are a pair of global transitions of $L$ which are in conflict in $v$.

(c) Does $L$ contain any deadlocks? If it does, please give a list of global states of $L$ which are deadlocks.

(d) Does $L$ contain any livelocks? If it does, please give a list of global states of $L$ in which a livelock exists.

(e) Does $L$ contain a pair of independent transitions? If it does, give one example of two global transitions which are independent.

(f) Give a deterministic finite automaton $A_f$ accepting the language $\Sigma^* \setminus traces(L)$, where $\Sigma$ is the alphabet of $L$.

(g) Answer the question: Is $traces(L_1) \subseteq traces(L)$? Please use the automaton $A_f$ constructed in the previous step. If the answer is no, give a word in $traces(L_1) \setminus traces(L)$.

**Note! More assignments on the other side of the paper.**

---

The name of the course, the course code, the date, your name, your student id, and your signature must appear on every sheet of your answers.

**Assignment 3** (a) Write a part of a Promela program that atomically swaps the values of two local variables `x` and `y`. (The old value of `x` goes to `y` and vice versa.) Hint: you can freely use a temporary local variable `tmp` and you can assume all variables are of type `int`.

(b) Give two LTSs $L_b$ and $L'_b$ such that $L_b \leq_{tr} L'_b$ holds but $L_b \leq_{sim} L'_b$ does not hold.

(c) Give two LTSs $L_c$ and $L'_c$ such that $L_c \leq_{sim} L'_c$ holds but $L'_c \sim L_c$ does not hold.

(d) Is the following claim true: If $L_d$ and $L'_d$ are bisimilar then both $L_d \leq_{sim} L'_d$ and $L'_d \leq_{sim} L_d$ hold. Please justify your answer using a sentence or two.

(e) Define formally the notion: "livelock".

**Assignment 4** Give the formalisation of the following properties as past safety formulas:

(a) Processes 0 and 1 are never at the same time in the critical section. Use atomic propositions: $cs_0$ - process 0 is in the critical section, and $cs_1$ - process 1 is in the critical section.

(b) If a lock is released, it has been locked in the past. Use atomic propositions: *release* - the lock is being released, and *lock* - the lock is being locked.

(c) If the alarm is on, the system has crashed in the past and has not been reset after crashing. Use atomic propositions: *alarm* - the alarm is on, *crashed* - the system crashed, and *reset* - the system is being reset.

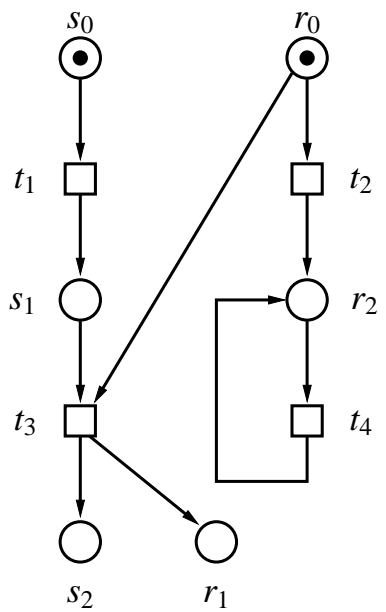

**Assignment 5** Create the reachability graph $G$ of the P/T-net $N$ below.

The name of the course, the course code, the date, your name, your student id, and your signature must appear on every sheet of your answers.